What do we need to know?

For each question, write down what we need to know to answer the question.

Q1

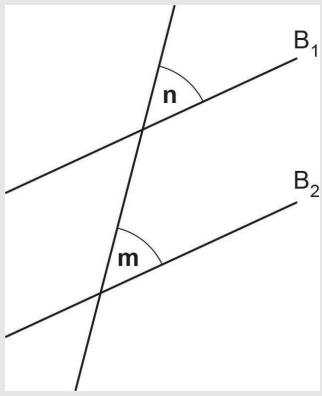

Are lines B_1 and B_2 parallel?

We need to know

Q2

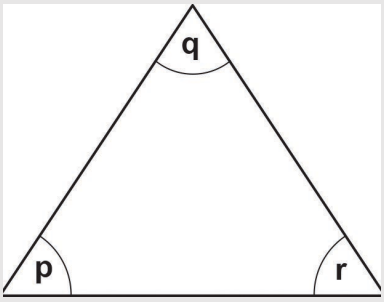

Is this an equilateral triangle?

We need to know

Q3

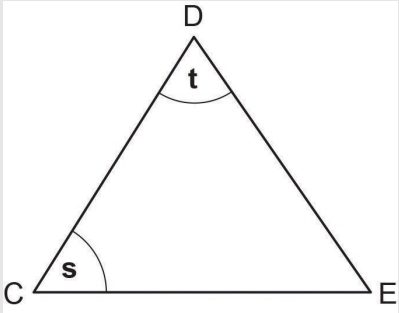

*Is angle **s** equal to angle **t**?*

We need to know

Q4

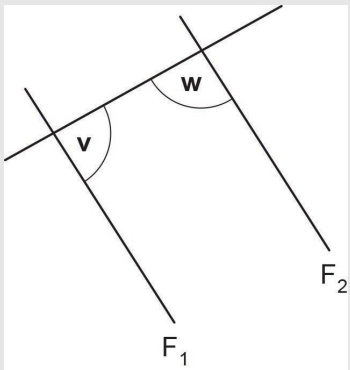

***v** + **w** = 180°*
Is this true?

We need to know

© Crown copyright 2023. This information is licensed under the Open Government Licence (nationalarchives.gov.uk) v 3.0